NAME _____ DATE _____

WAYS TO MAKE 10!

Showing number bonds according to matching the numbers.

1)

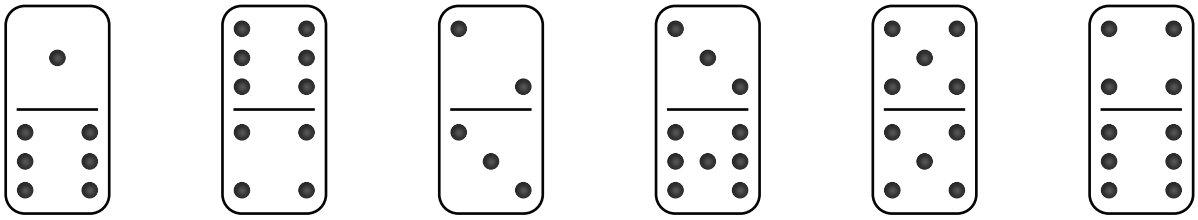

Color the dominoes that make 10.

2)

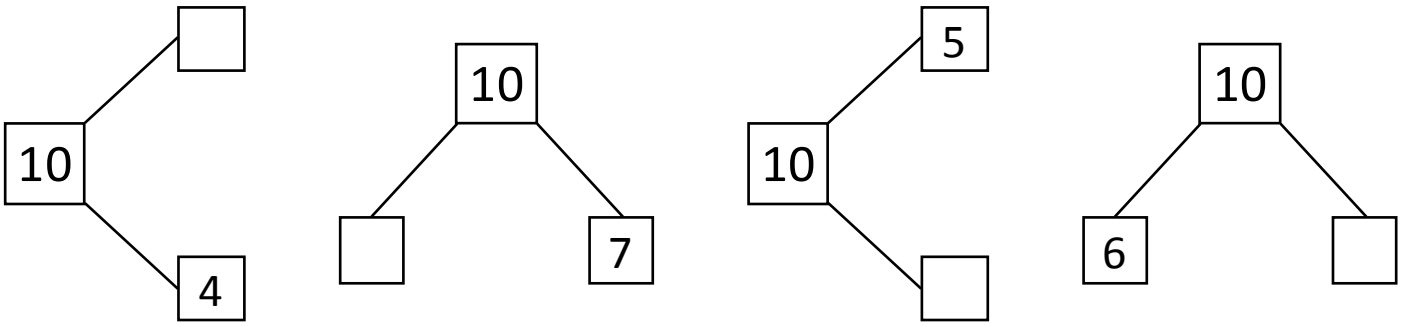

Complete the number bond for the dominoes you colored.

3) Complete the number sentences for the dominoes you colored.

9 + 1 = ☐

8 + ☐ = 6

4 + ☐ = ☐

3 + ☐ = 10

10 = ☐ + 5

10 = 6 + ☐

10 = ☐ + 1

10 = ☐ + 2

5 + ☐ = 10

☐ = 6 + 4

☐ + 0 = 10

10 = 7 + ☐

edubuzzkids.com © 2013. All Rights Reserved.